DATA: / /

NUMERAIS DE 0 A 9

OUÇA O QUE SE DIZ NO TEXTO **AS TIAS**.

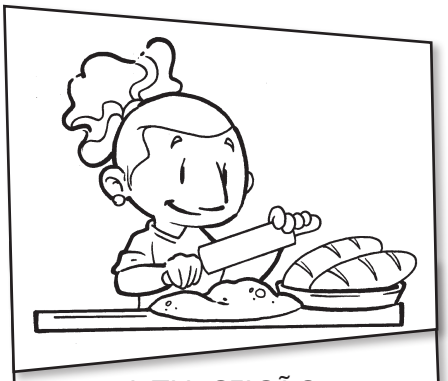

A TIA CEIÇÃO
AMASSA O PÃO.

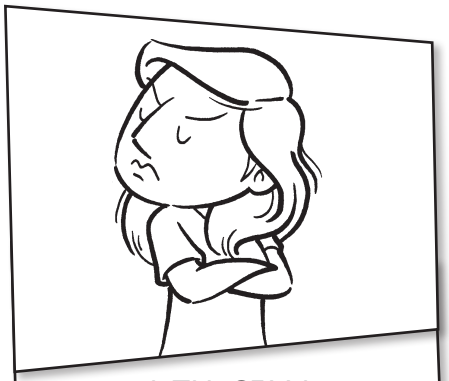

A TIA CEMA
TEIMA QUE TEIMA.

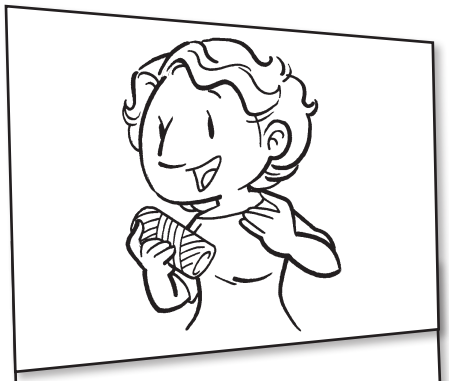

A TIA CATARINA
CATA A LINHA.

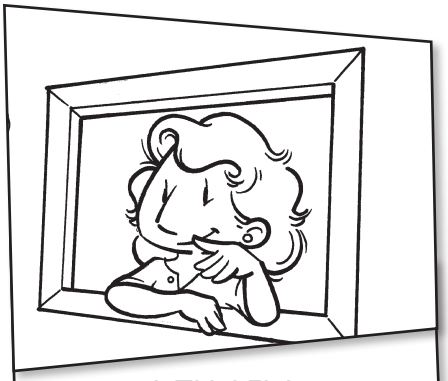

A TIA LELA
ESPIA NA JANELA.

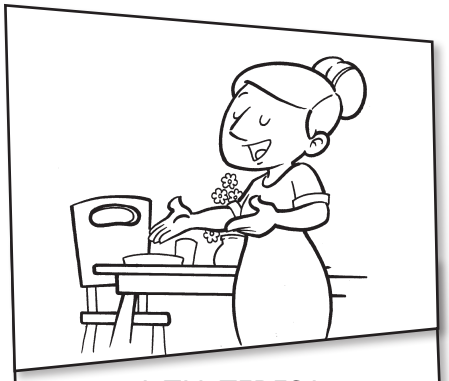

A TIA TERESA
BOTA A MESA.

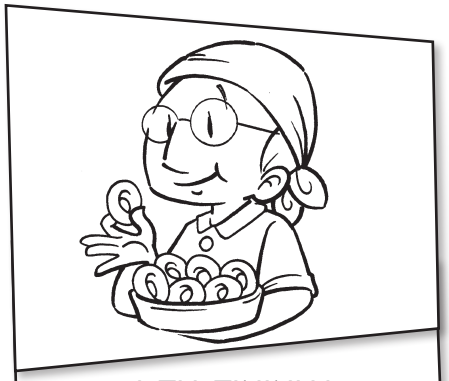

A TIA TININHA
FAZ ROSQUINHA.

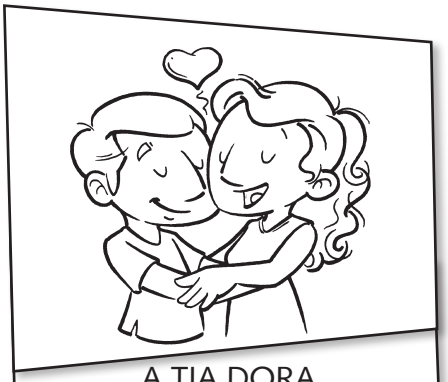

A TIA DORA
SÓ NAMORA.

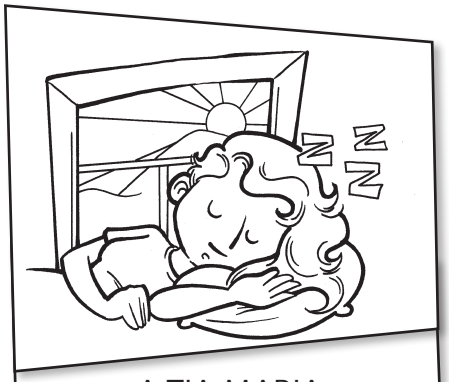

A TIA MARIA
DORME DE DIA.

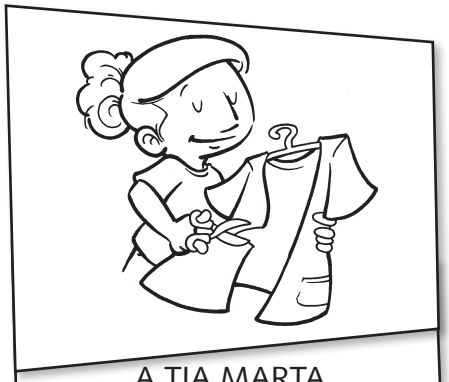

A TIA MARTA
CORTA A BATA. (...)

ELIAS JOSÉ. IN: *NAMORINHO DE PORTÃO*. COLEÇÃO GIRASSOL. 2ª EDIÇÃO. SÃO PAULO: MODERNA, 2002. P.45 (TRECHO).

DATA: / /

- **O TEXTO SE REFERE A QUE MEMBRO DA FAMÍLIA?**_____
- **VOCÊ TEM QUANTAS TIAS? DESENHE-AS E ESCREVA O NUMERAL QUE CORRESPONDE A SUA QUANTIDADE.**

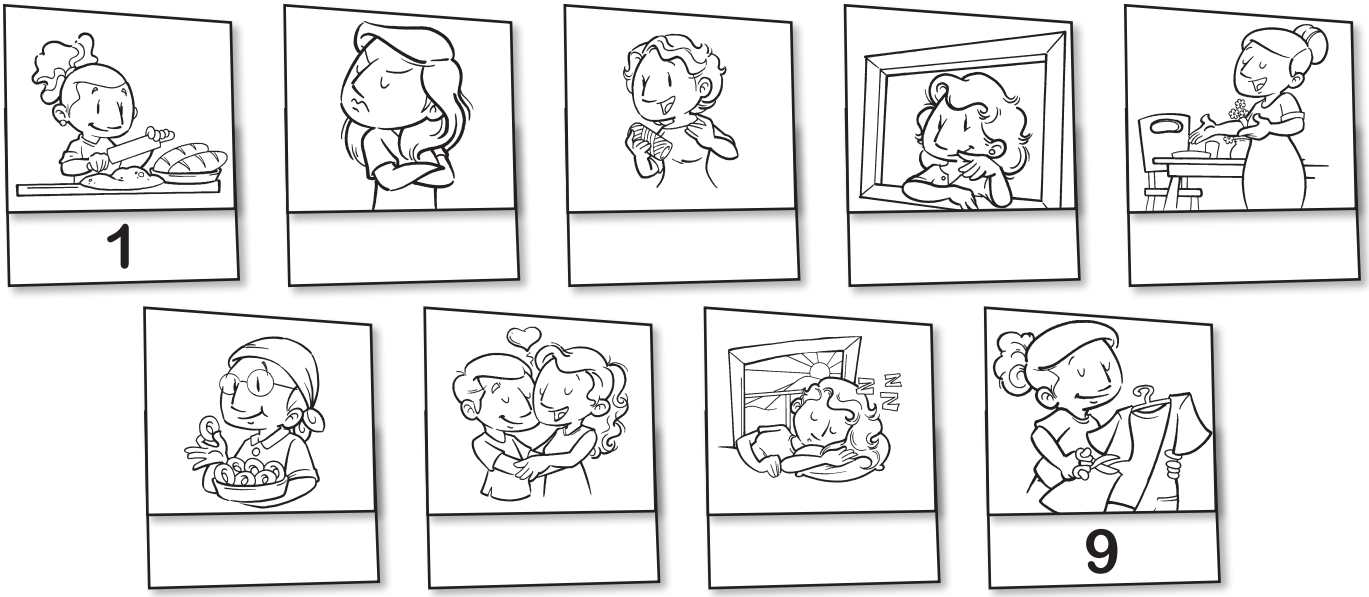

- **VEJA A ORDEM EM QUE AS TIAS APARECEM NO TEXTO, ENUMERE-AS E CIRCULE AQUELA DE QUE VOCÊ MAIS GOSTOU.**

DATA: ____ / ____ / ____

CONTE QUANTOS BRINQUEDOS CADA CRIANÇA POSSUI. DEPOIS, REGISTRE O NÚMERO CORRETO.

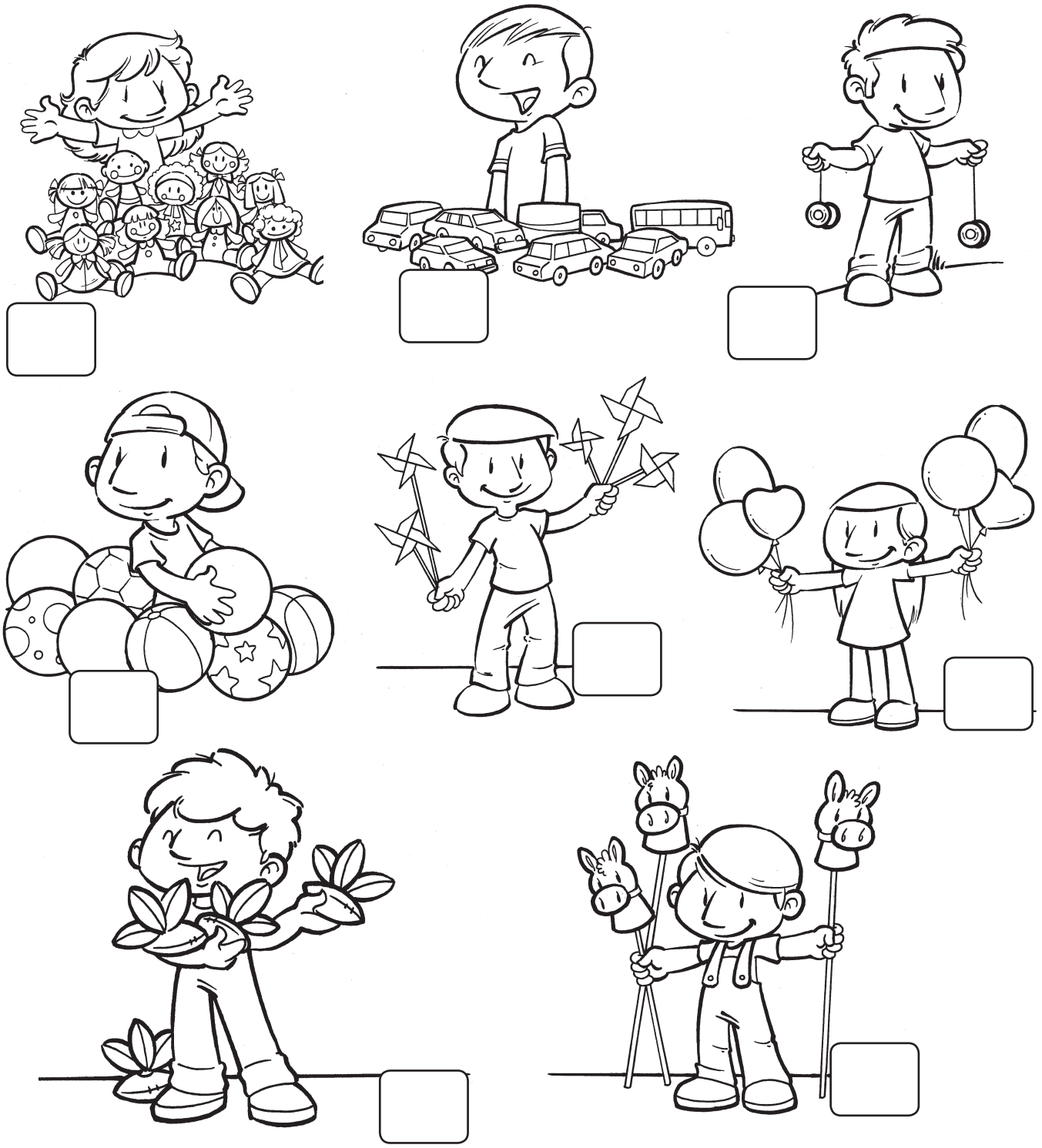

DATA: / /

COMPLETE A SEQUÊNCIA.

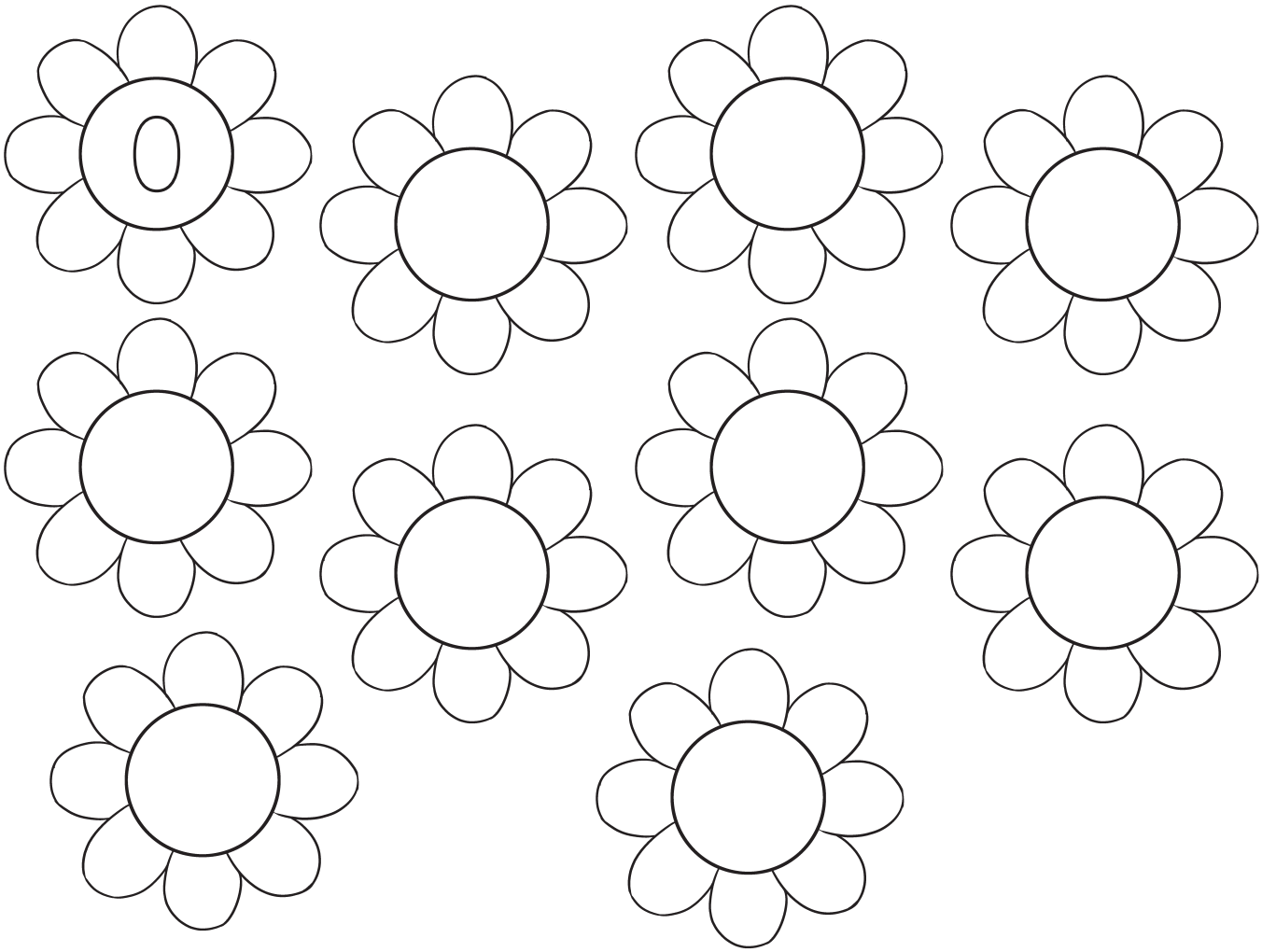

RISQUE O NUMERAL QUE ESTÁ NA POSIÇÃO IGUAL À DO NUMERAL DO MODELO:

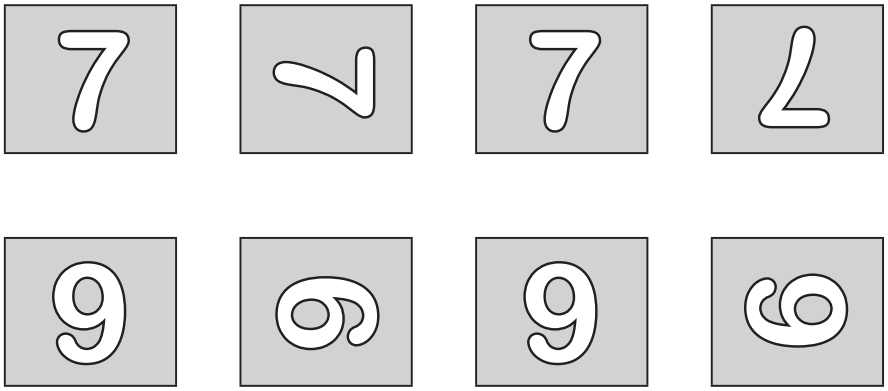

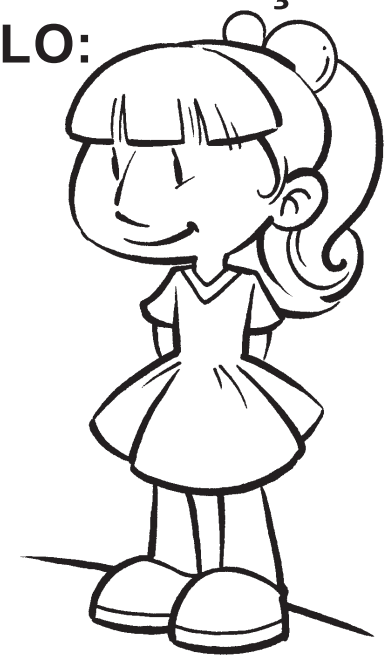

DATA: ___ / ___ / ___

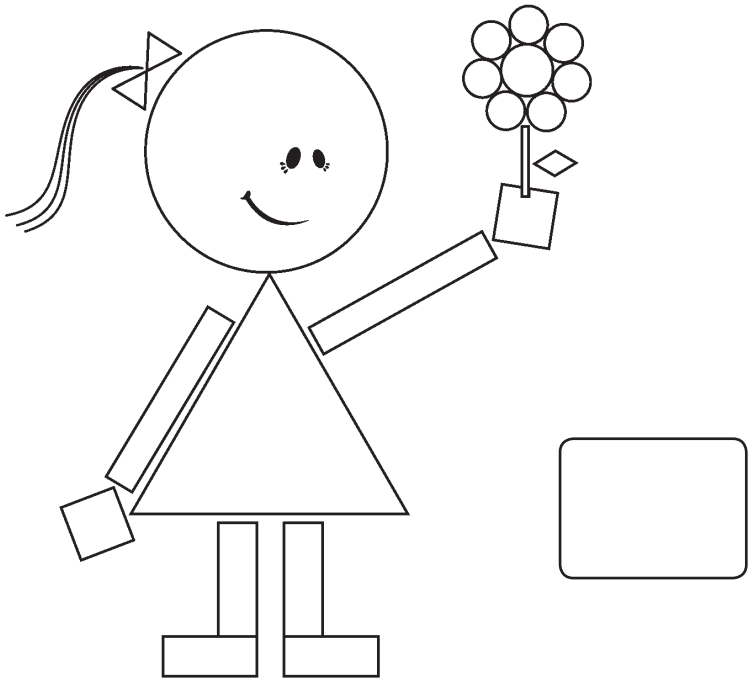

QUAL FORMA GEOMÉTRICA APARECE NOVE VEZES NO DESENHO ABAIXO? PINTE-A E ESCREVA ESSE NUMERAL.

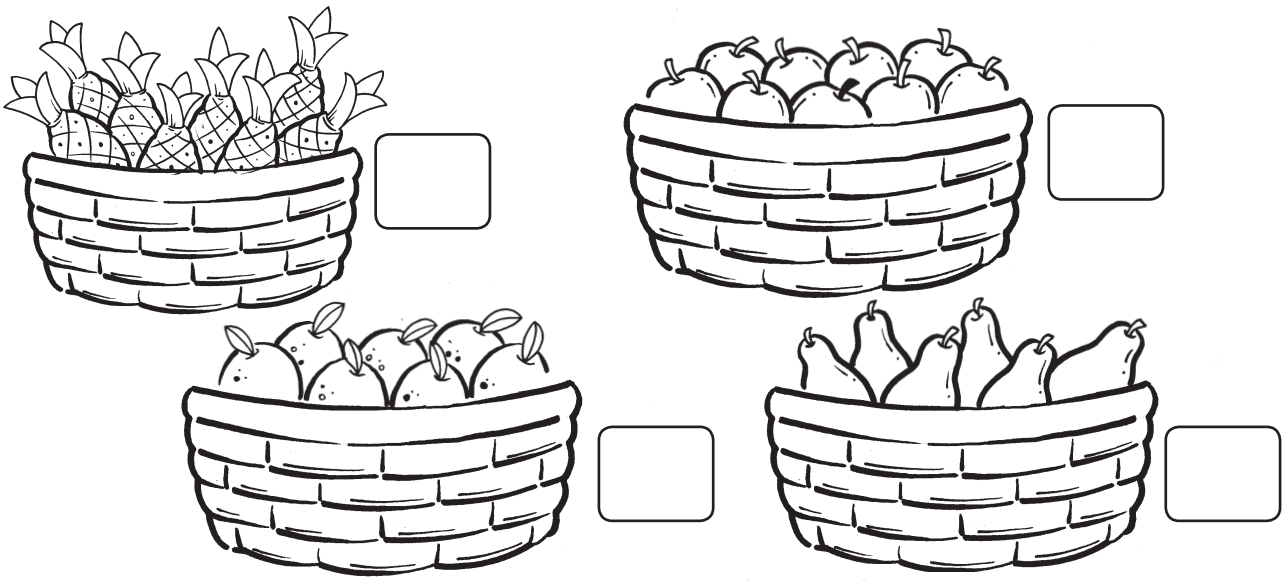

LUCIANA FOI À FEIRA, COMPROU FRUTAS E COLOCOU-AS NAS CESTAS. CONTE QUANTAS FRUTAS ELA COLOCOU EM CADA CESTA E ESCREVA O NUMERAL AO LADO.

DATA: ___ / ___ / ___

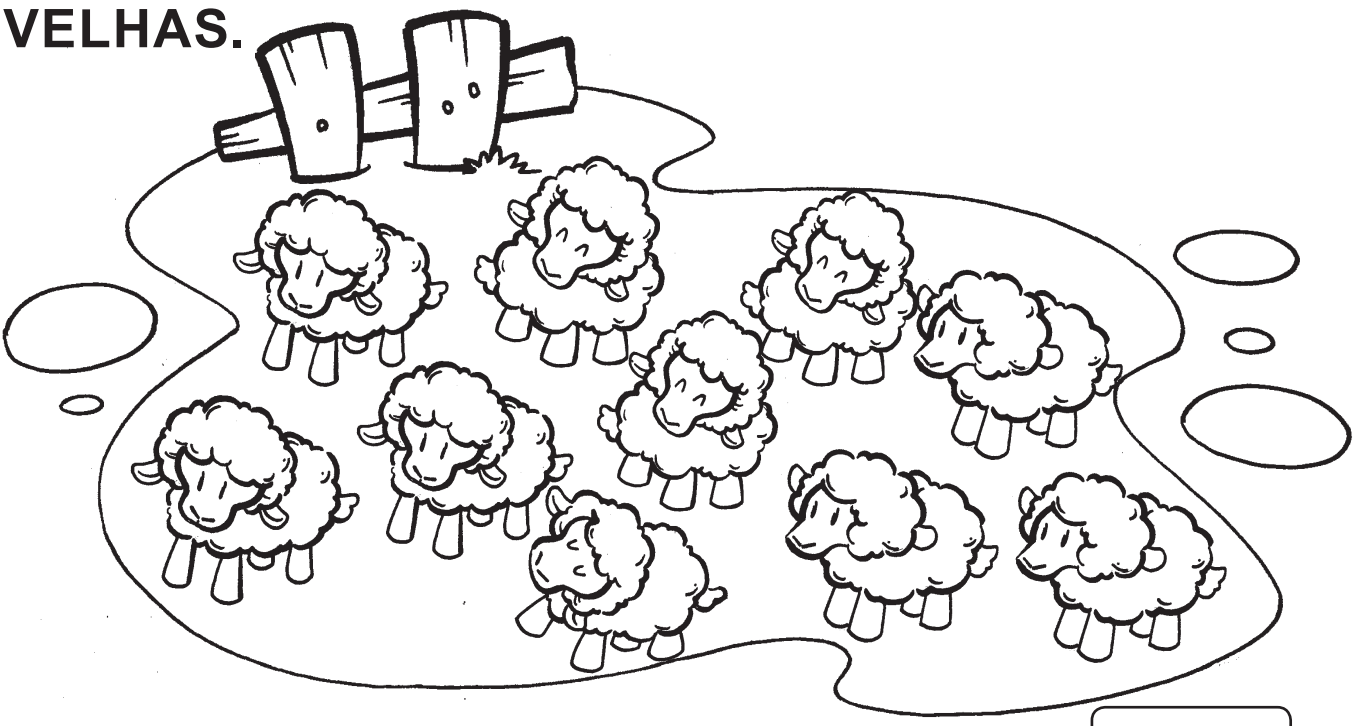

OBSERVE A CENA, DEPOIS, ENUMERE AS OVELHAS.

• HÁ QUANTAS OVELHAS NESSA CENA? ☐

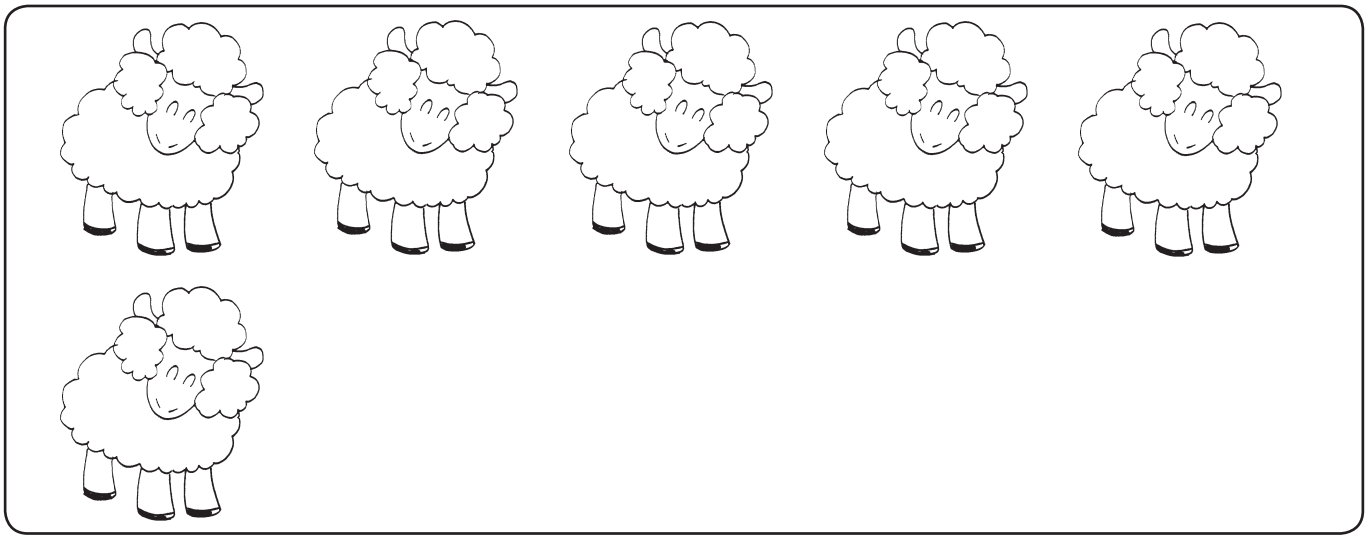

COMPLETE O CONJUNTO ABAIXO COM OVELHAS ATÉ CHEGAR À QUANTIDADE DE 10 OVELHAS. DEPOIS, PINTE-AS.

QUANTAS OVELHAS VOCÊ DESENHOU? ☐

DATA: / /

PINTE 10 OBJETOS DE CADA COLEÇÃO.

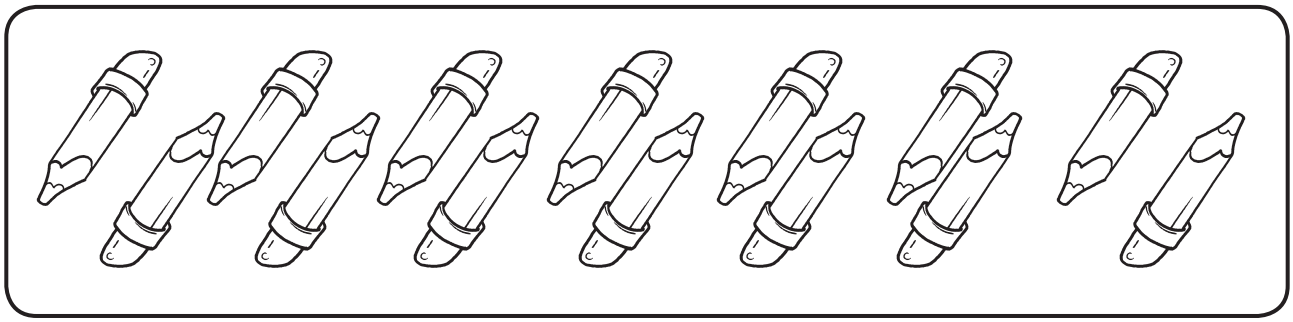

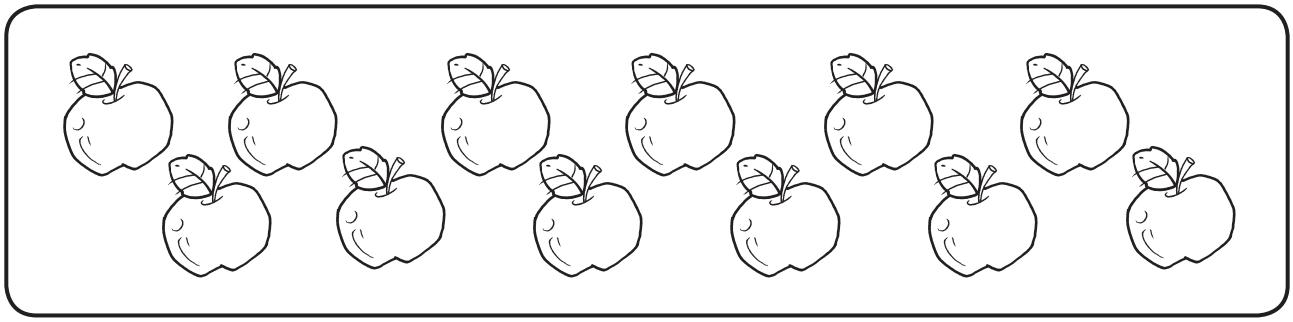

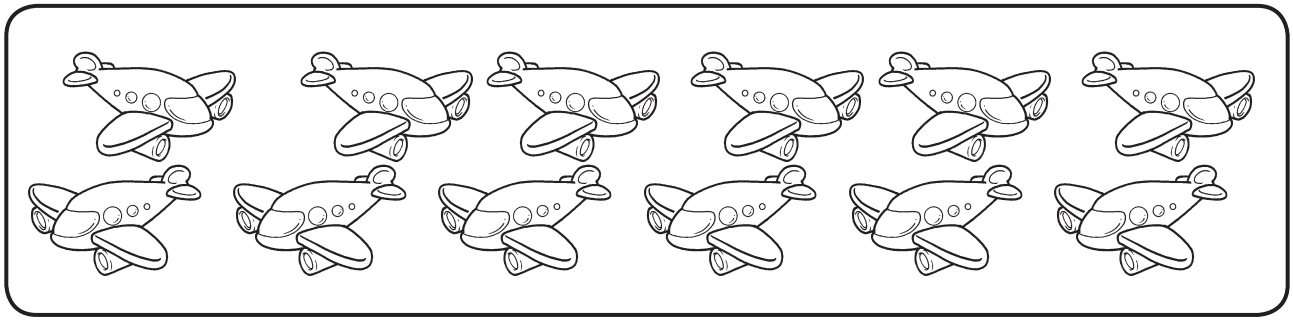

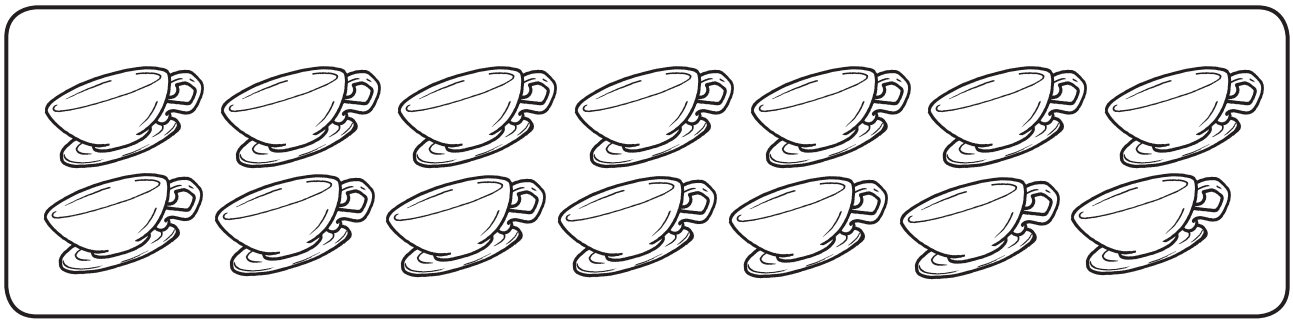

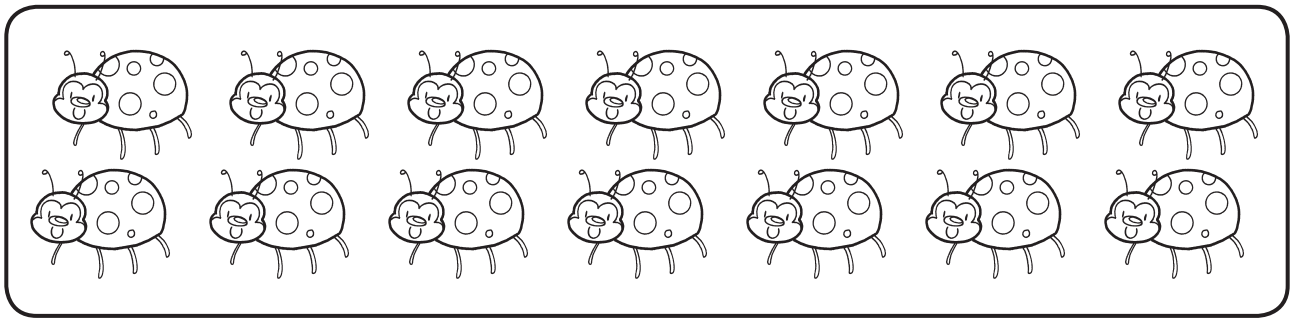

DATA: / /

VOCÊ SABE COMO SÃO CHAMADAS AS TIAS DO TEXTO? VAMOS CONTAR AS LETRAS DOS SEUS NOMES E ESCREVER, ABAIXO DE CADA UMA, O NUMERAL CORRESPONDENTE.

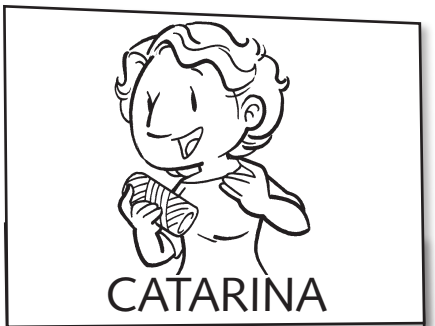
CATARINA

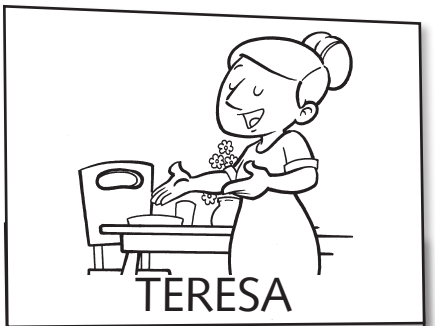
TERESA

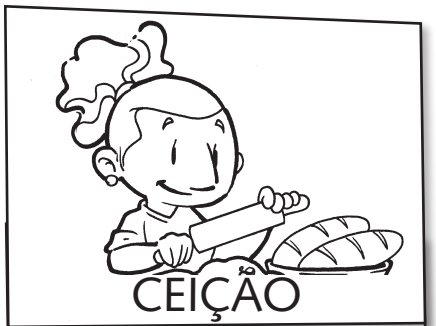
CEIÇÃO

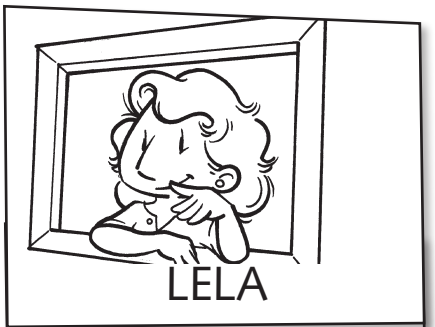
LELA

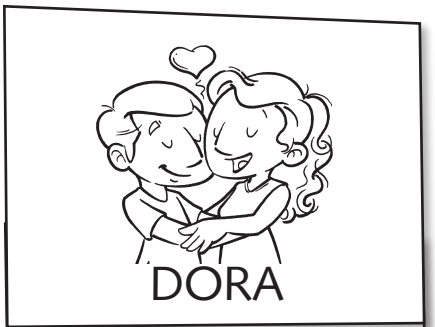
DORA

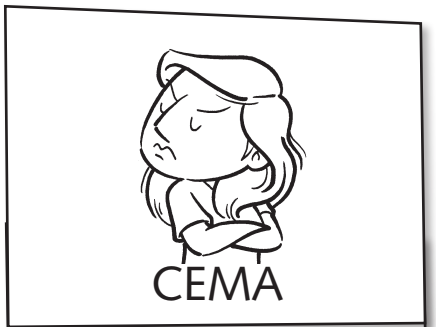
CEMA

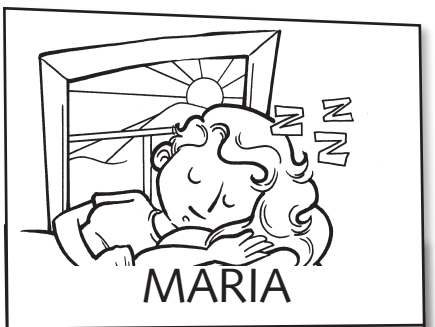
MARIA

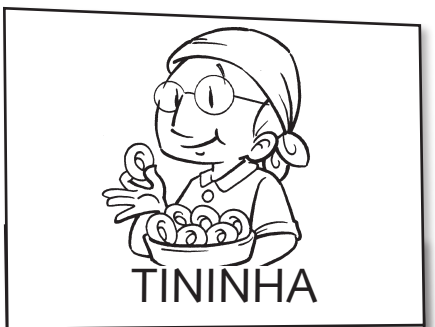
TININHA

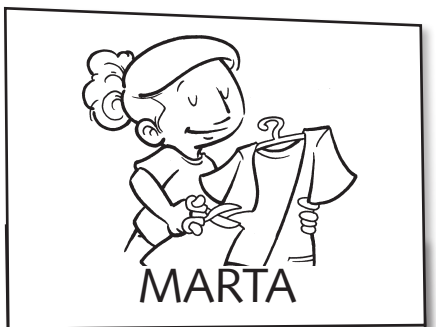
MARTA

DATA: / /

MARQUE UM X NO NUMERAL CORRESPONDENTE À QUANTIDADE DE OBJETOS CONTIDOS NOS CONJUNTOS.

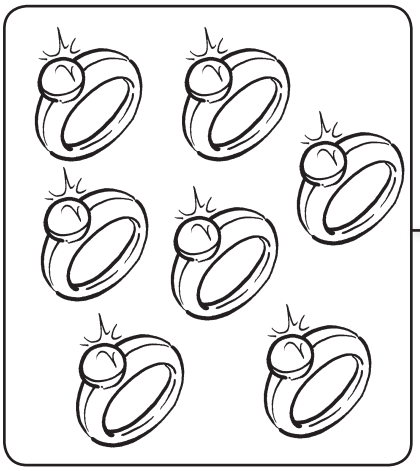

7
5
4

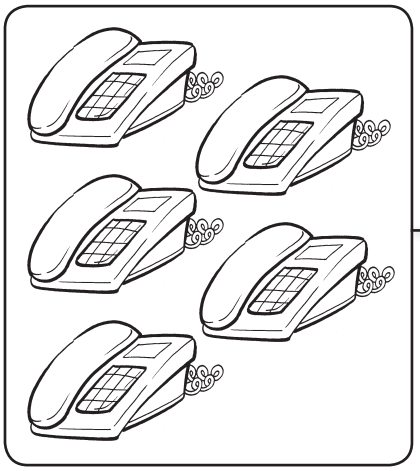

4
5
8

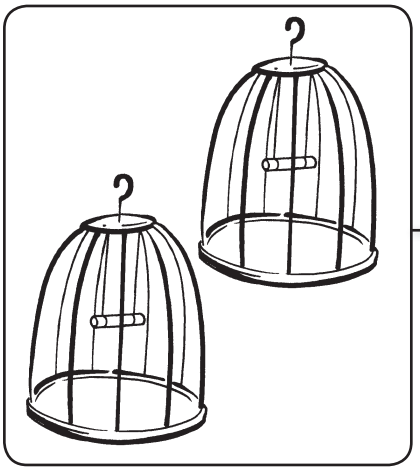

3
1
2

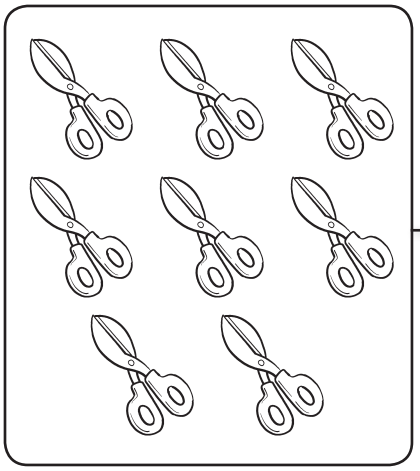

9
8
7

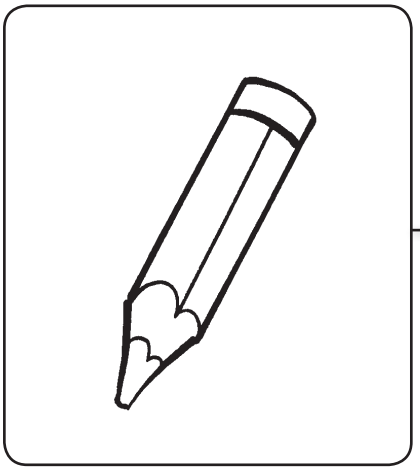

2
0
1

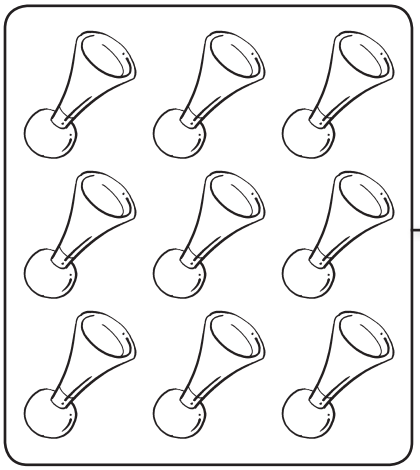

7
9
6

DATA: / /

CONTE AS FORMAS GEOMÉTRICAS E ESCREVA A SUA QUANTIDADE ABAIXO DE CADA COLUNA.

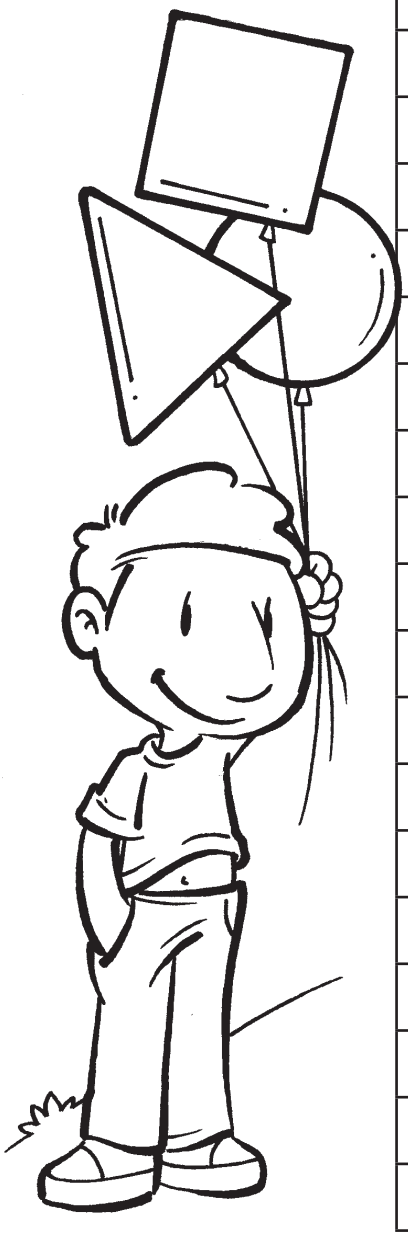

■		●		▲	●	■	
	▲	●	■	▲	●	■	▲
■	▲		■	▲	●	■	
	▲	●		▲	●		▲
■	▲		■	▲		■	
■	▲	●	■	▲	●	■	▲
■	▲		■	▲	●	■	
		●		▲		■	▲
■	▲	●		▲	●	■	▲
	▲	●	■	▲	●	■	▲
■		●	■	▲	●	■	▲
■	▲		■	▲		■	▲
	▲	●		▲	●	■	
■	▲		■	▲		■	▲
■	▲	●		▲	●	■	▲
■	▲	●	■	▲	●	■	
■	▲	●		▲	●	■	▲
■	▲	●	■	▲	●	■	
■	▲		■	▲	●		

DATA: ___/___/___

VAMOS CONTINUAR COMPLETANDO OS NUMERAIS!

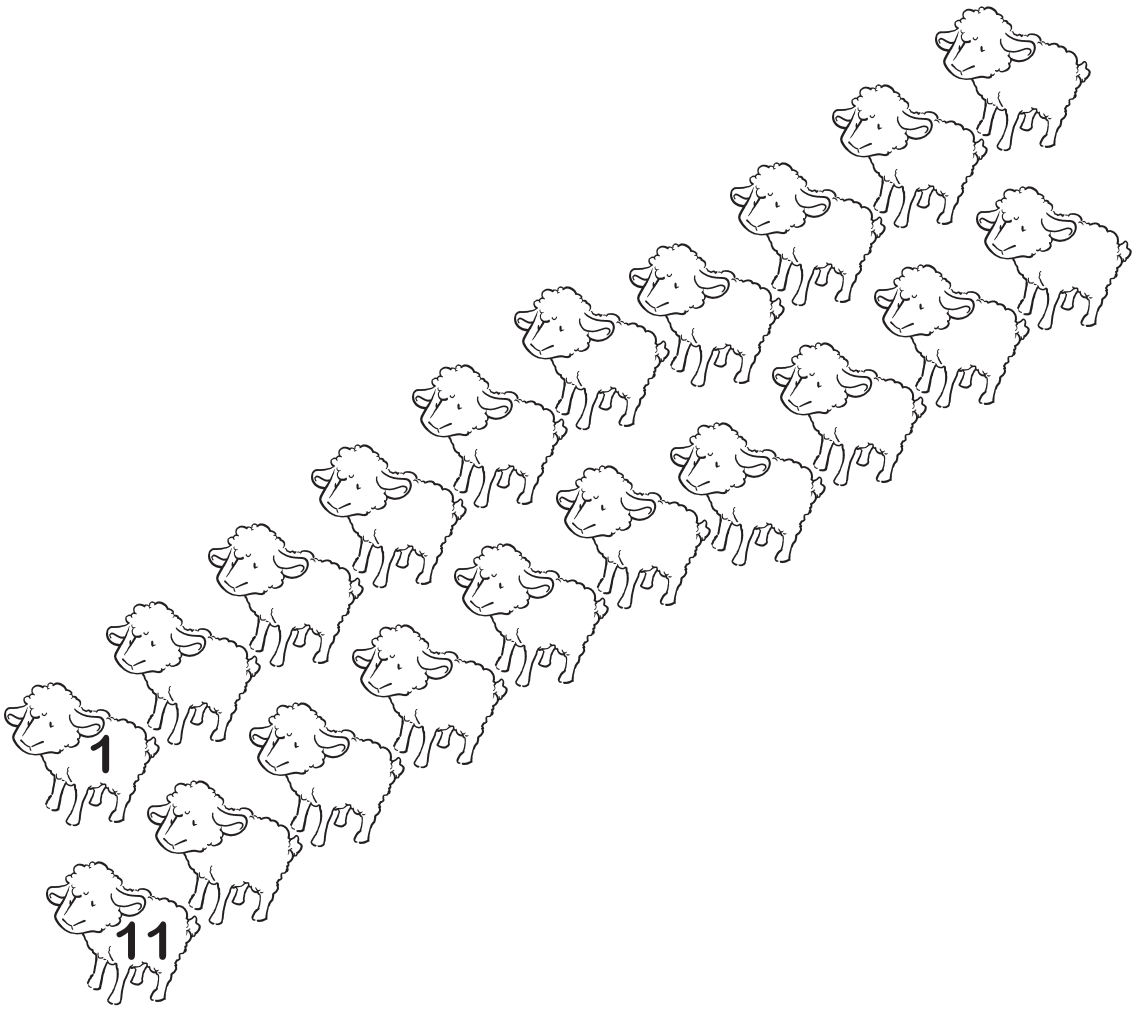

AGORA, ESCREVA OS NUMERAIS QUE ESTÃO FALTANDO.

_____ 7	11 _____	_____ 6
10 _____	_____ 9	_____ 13
_____ 16	3 _____	_____ 15

DATA: / /

PINTE O GRUPO QUE CONTÉM A MESMA QUANTIDADE DO NÚMERO QUE ESTÁ EM DESTAQUE.

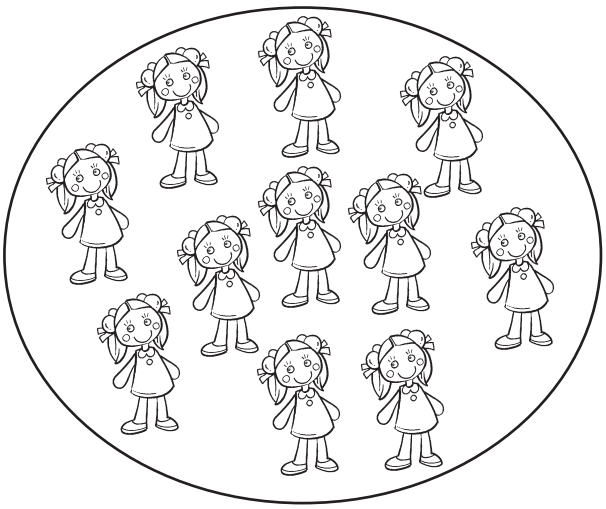

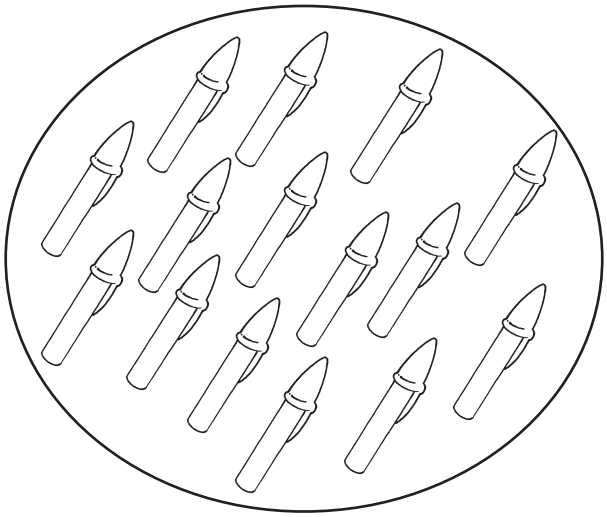

12

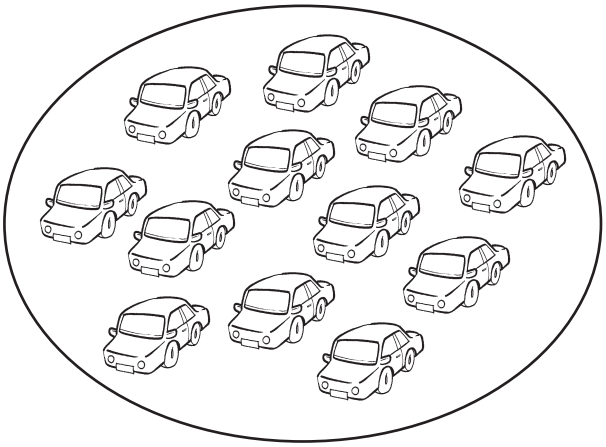

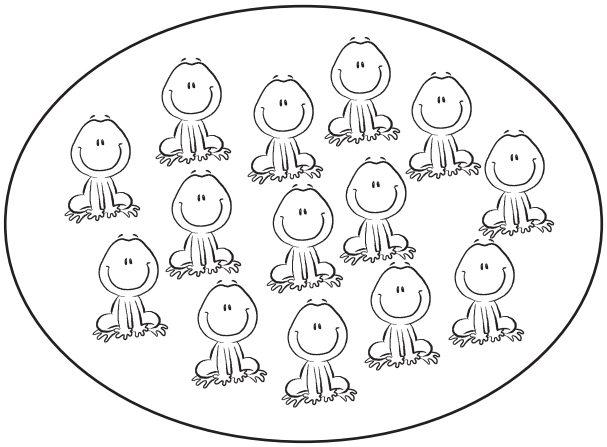

DATA: / /

ESCREVA, COM A AJUDA DA RÉGUA NUMÉRICA, OS NUMERAIS QUE VÊM ANTES E DEPOIS.

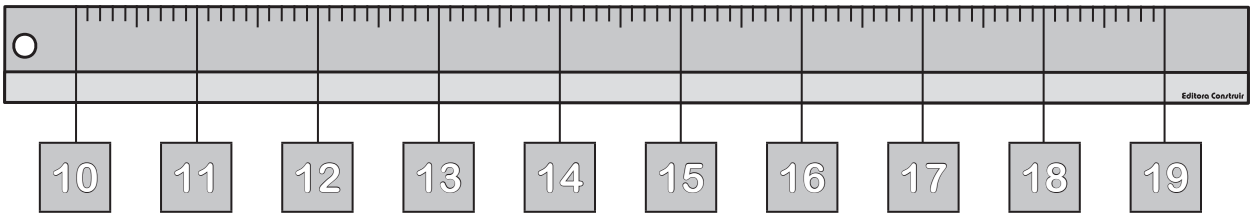

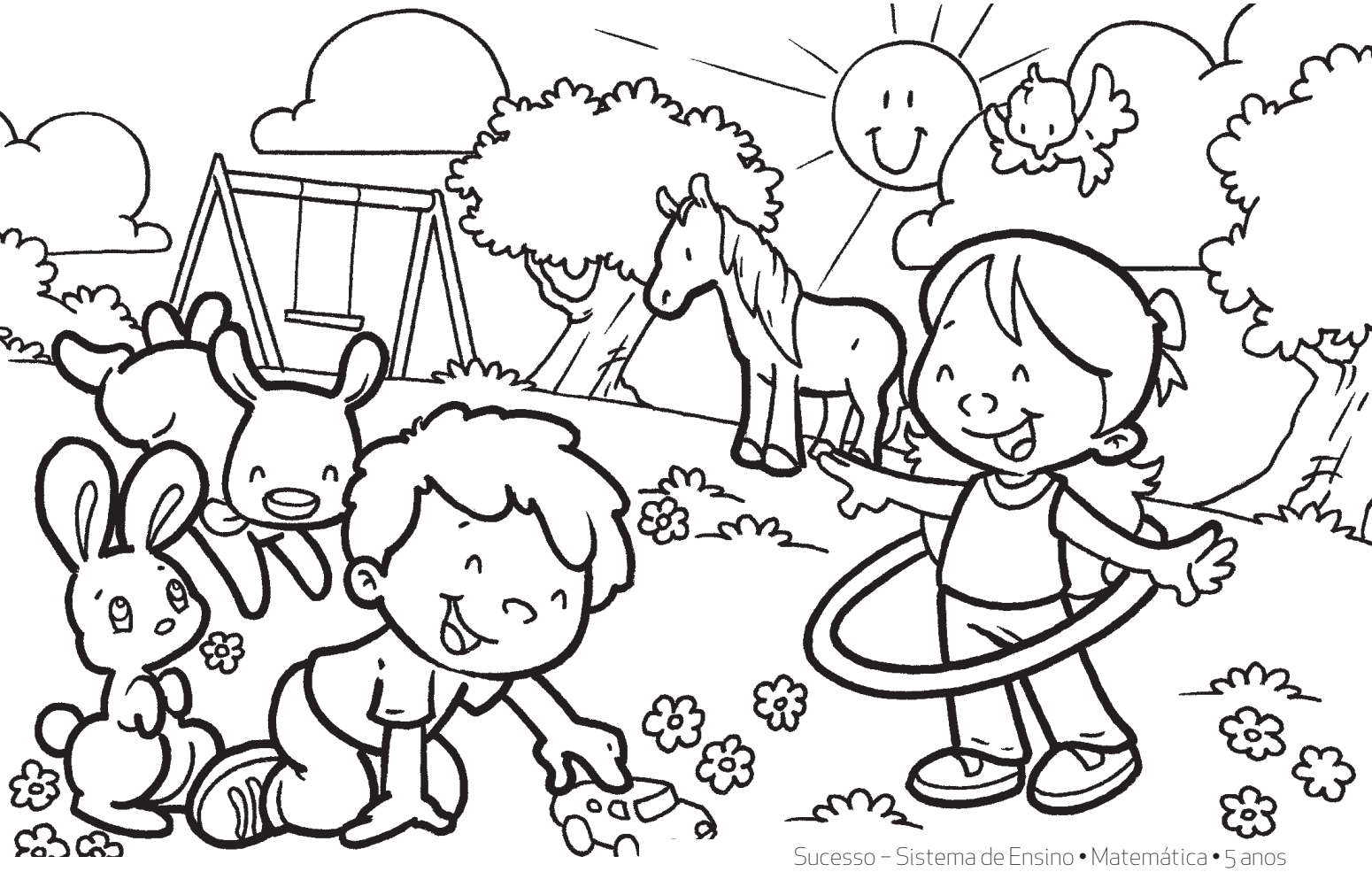

	11	
	15	

	18	
	14	

DATA: / /

ENCONTRE E CIRCULE OS NUMERAIS 11, 13 E 14.

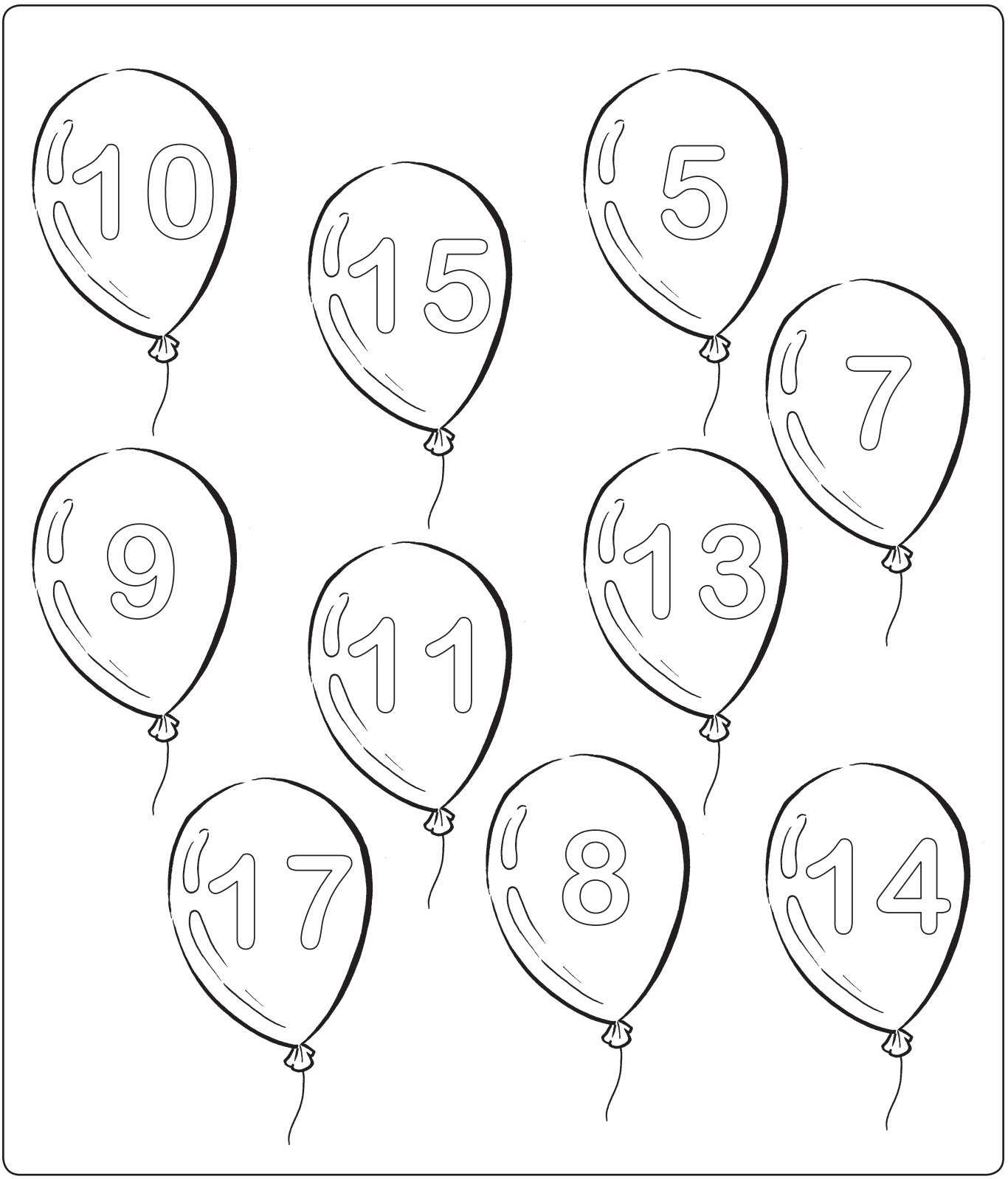

DATA: / /

FAÇA UM X NO GRUPO QUE CONTÉM O NÚMERO DE ELEMENTOS CORRESPONDENTE À INDICAÇÃO DA ETIQUETA.

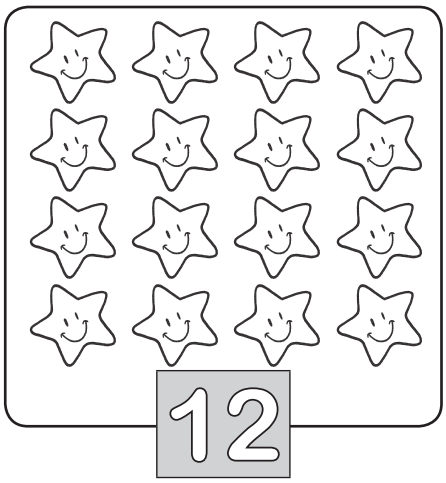

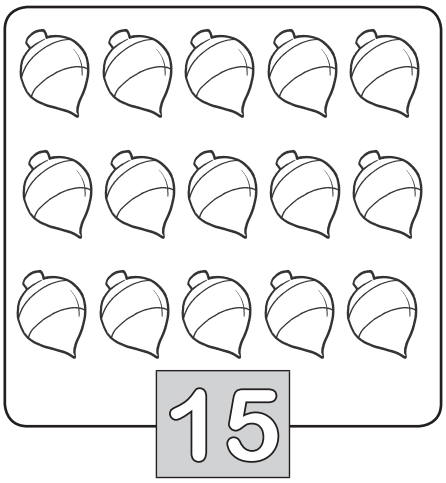

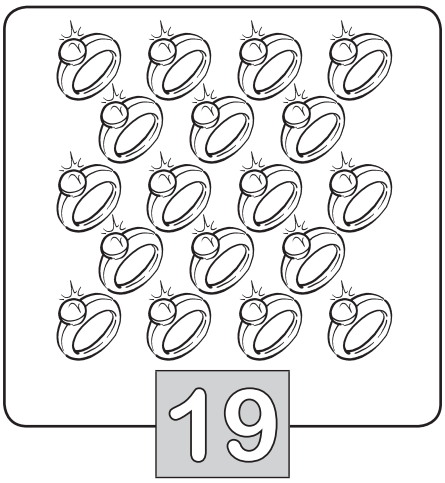

LIGUE OS GRUPOS ÀS QUANTIDADES CORRESPONDENTES.

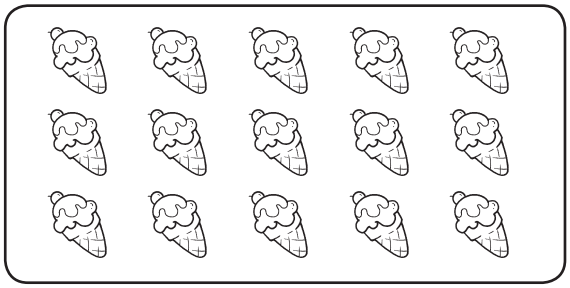

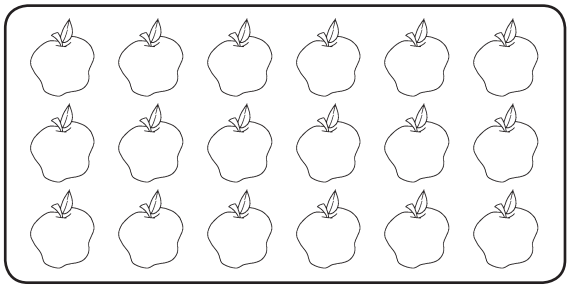

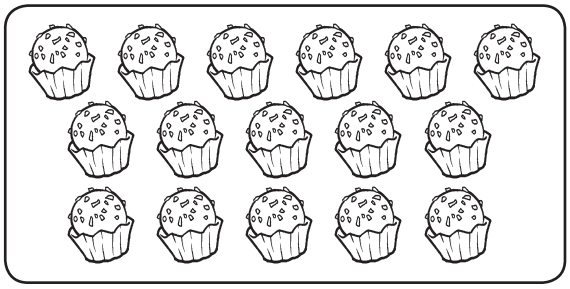

18

16

15

DATA: / /

COMPLETE A SEQUÊNCIA NUMÉRICA.

10				14			17		

VAMOS BRINCAR DE BOLINHAS DE SABÃO! COLOQUE OS NÚMEROS QUE ESTÃO DENTRO DAS BOLHAS EM ORDEM CRESCENTE.

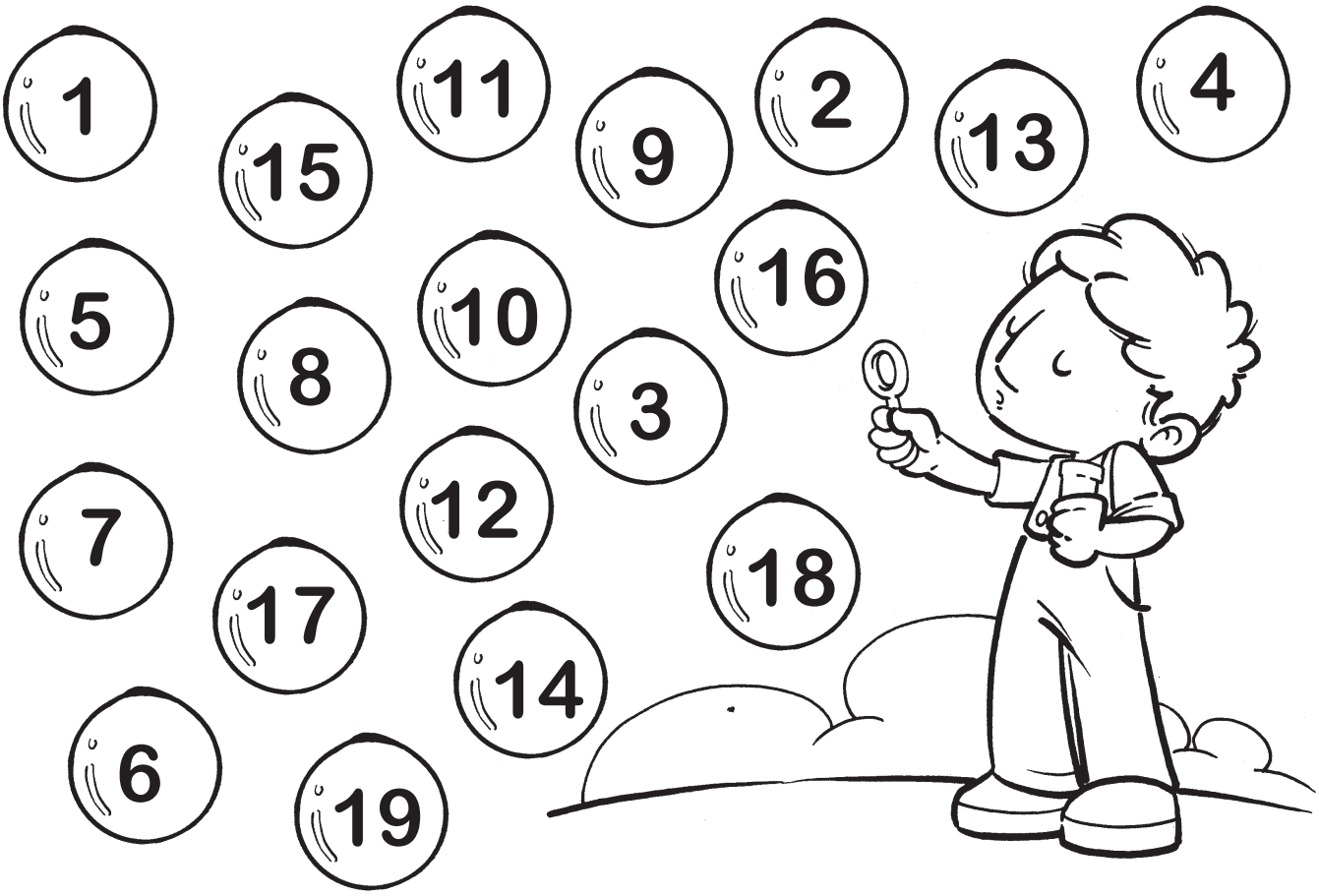

DATA: / /

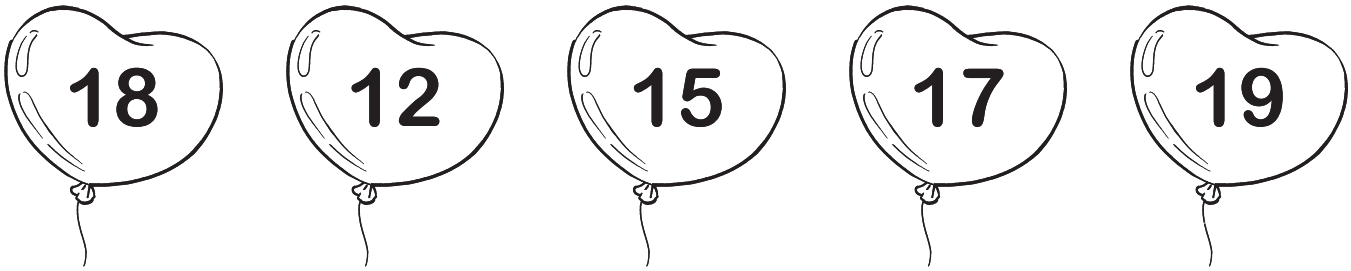

LIGUE CADA BALÃO AO NUMERAL CORRESPONDENTE.

19 18 12 15 17

PINTE O ESPAÇO DO NUMERAL, DE ACORDO COM A QUANTIDADE DAS BOLINHAS EM DESTAQUE.

8	19	19	16
13	15	0	1
12	14	3	11
14	5	16	10

DATA: / /

OBSERVE O AVIÃO. CONTE AS FIGURAS IGUAIS, E DEPOIS, ESCREVA ABAIXO O NUMERAL CORRESPONDENTE.

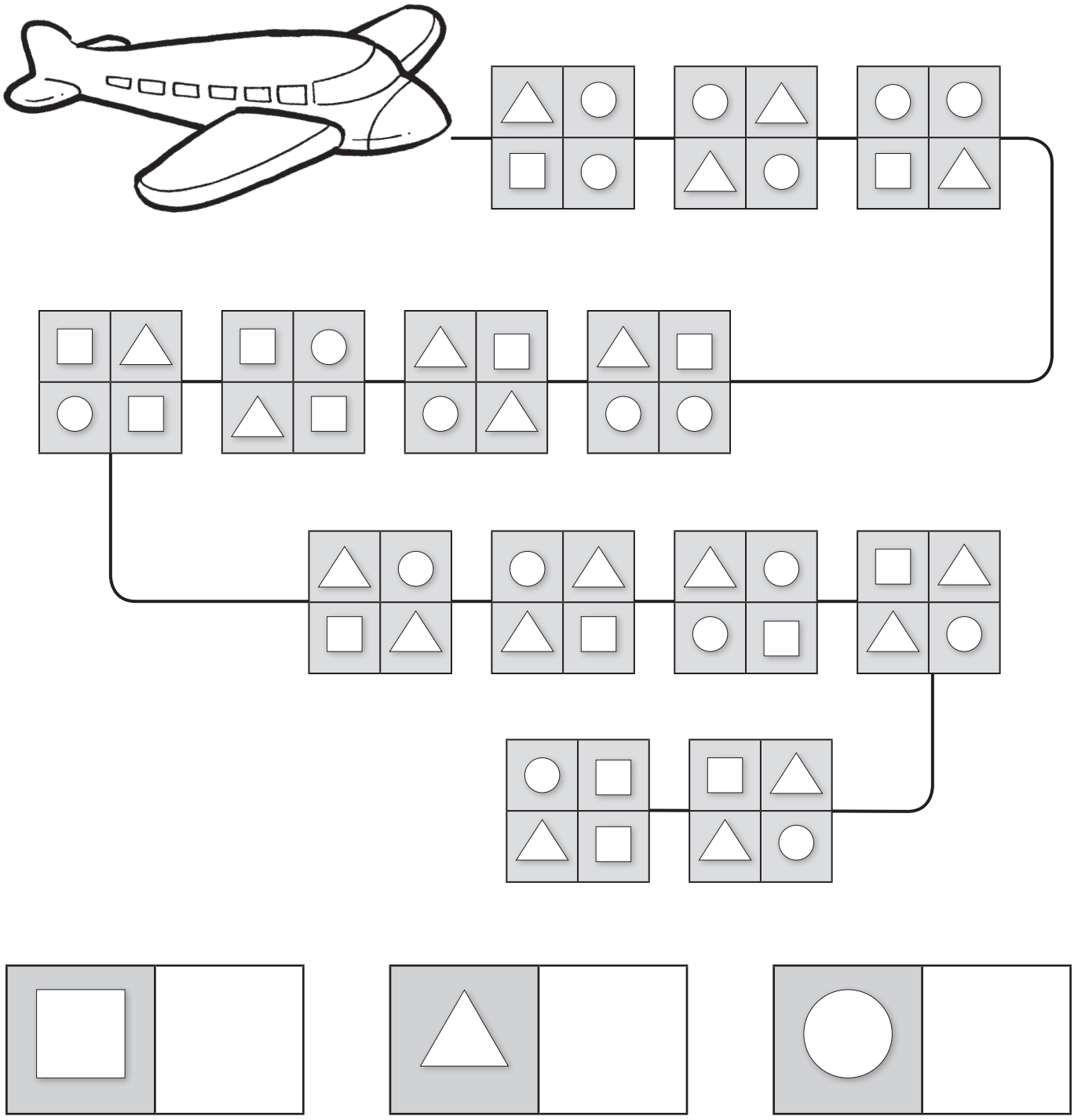

DATA: / /

COMPLETE ESCREVENDO OS NUMERAIS ATÉ 29. VEJA QUE IRÃO FICAR NA ORDEM CRESCENTE.

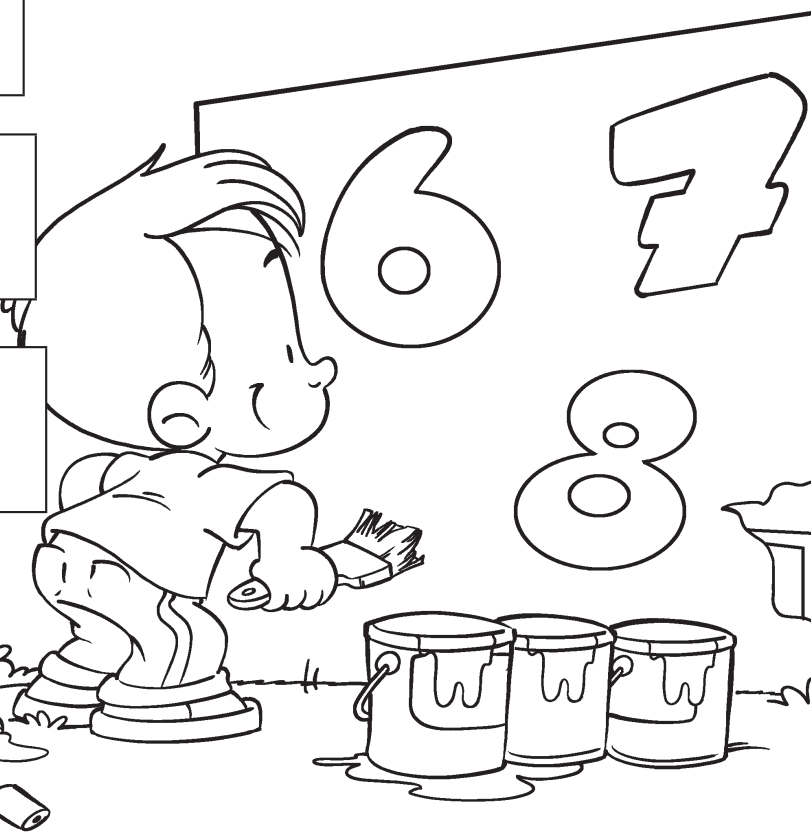

1					

DATA: / /

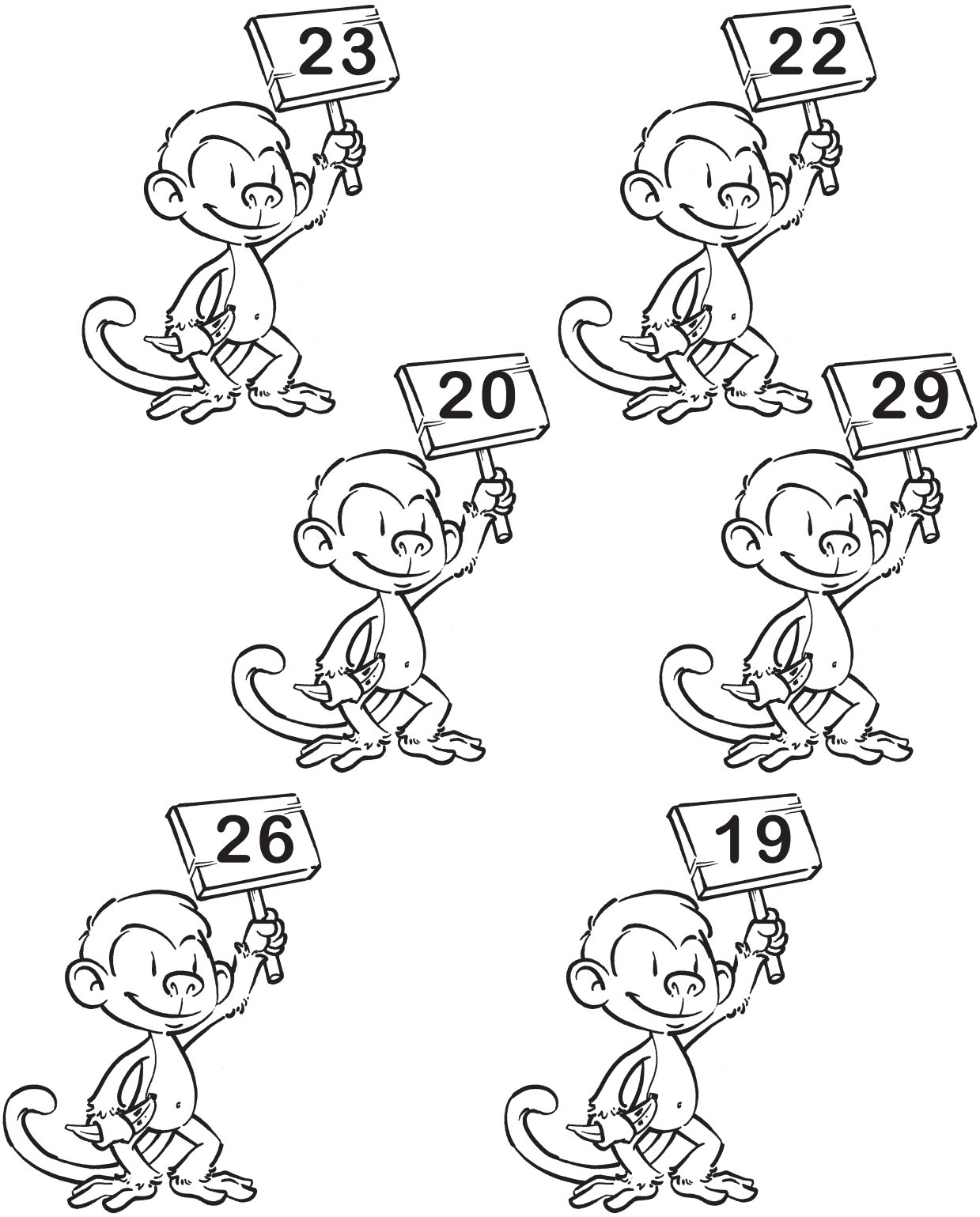

PINTE OS MACAQUINHOS QUE ESTÃO COM OS NUMERAIS 20, 23, 26 E 29.

DATA: / /

DESENHE A QUANTIDADE DE ELEMENTOS DE ACORDO COM A REPRESENTAÇÃO NA ETIQUETA.

21

15

PINTE O QUADRADINHO QUE CONTÉM O NUMERAL **MAIOR** DO QUE O QUE ESTÁ EM DESTAQUE.

13

15	2
8	10

27

8	29
10	16

DATA: / /

PINTE ESTE BALÃO COM LÁPIS COLORIDO, SEGUINDO A LEGENDA E VEJA COMO VAI FICAR LINDO.

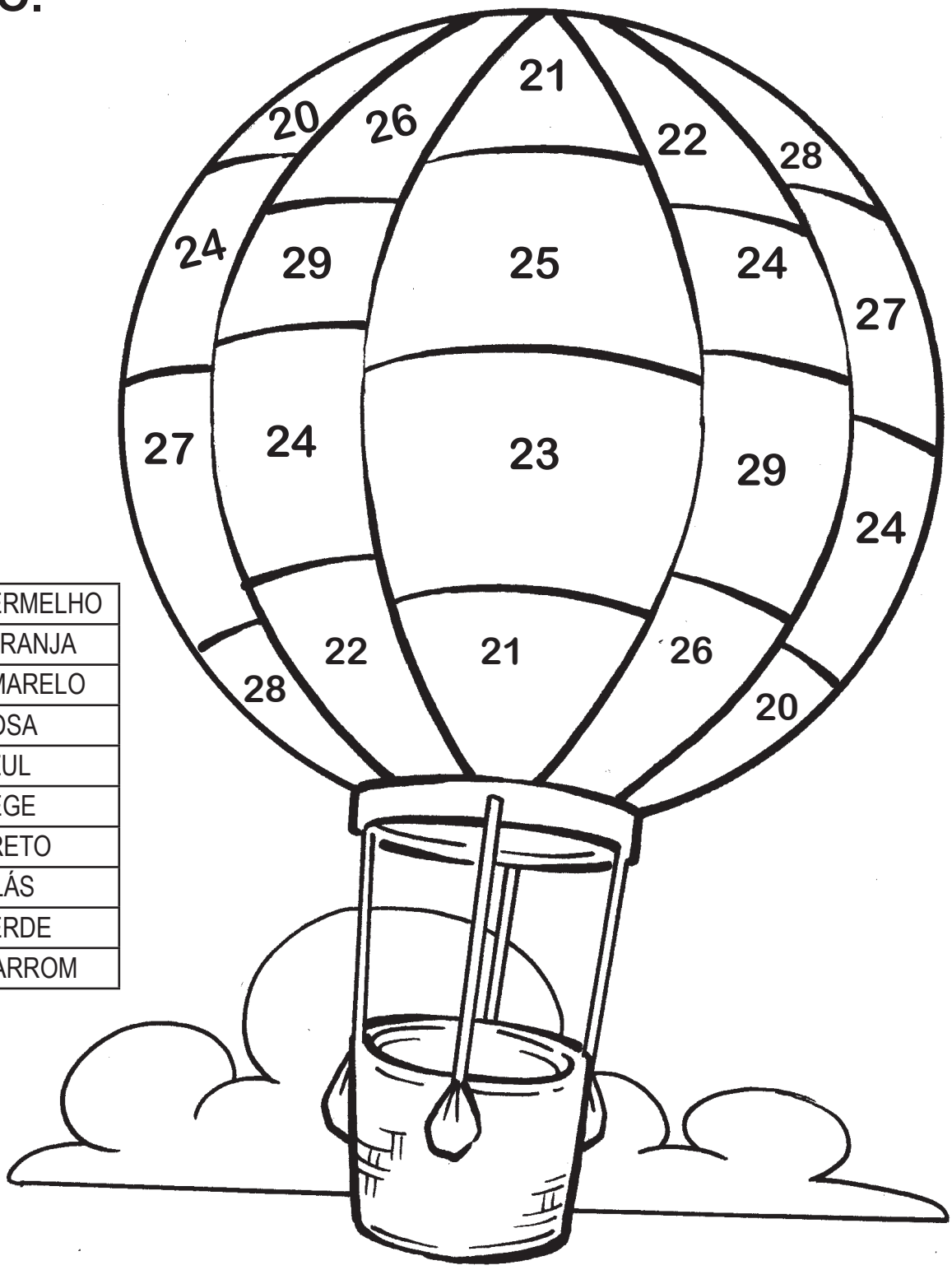

20	VERMELHO
21	LARANJA
22	AMARELO
23	ROSA
24	AZUL
25	BEGE
26	PRETO
27	LILÁS
28	VERDE
29	MARROM

DATA: ___ / ___ / ___

ESCREVA OS NUMERAIS EM ORDEM CRESCENTE.

24 21 27 30 22

23 28 29 26 25

ESCREVA OS NUMERAIS QUE VÊM ANTES E DEPOIS.

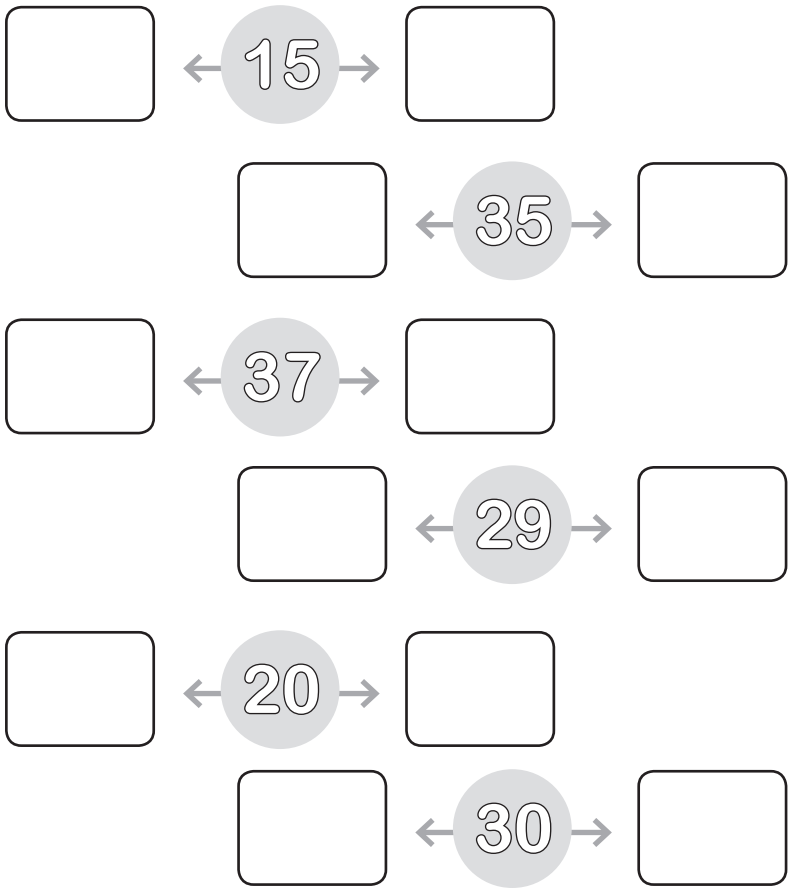

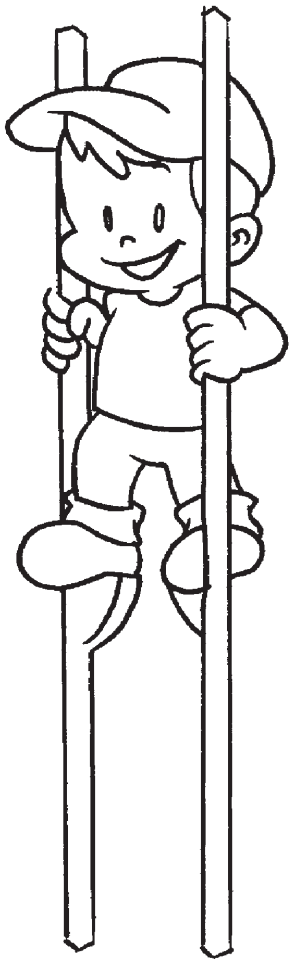

DATA: / /

DEPOIS DO **30**, TEMOS OUTROS NUMERAIS, CONTINUE ESCREVENDO.

31

32

33

34

35

36

37

38

39

DATA: / /

MARQUE **40** CORAÇÕES.

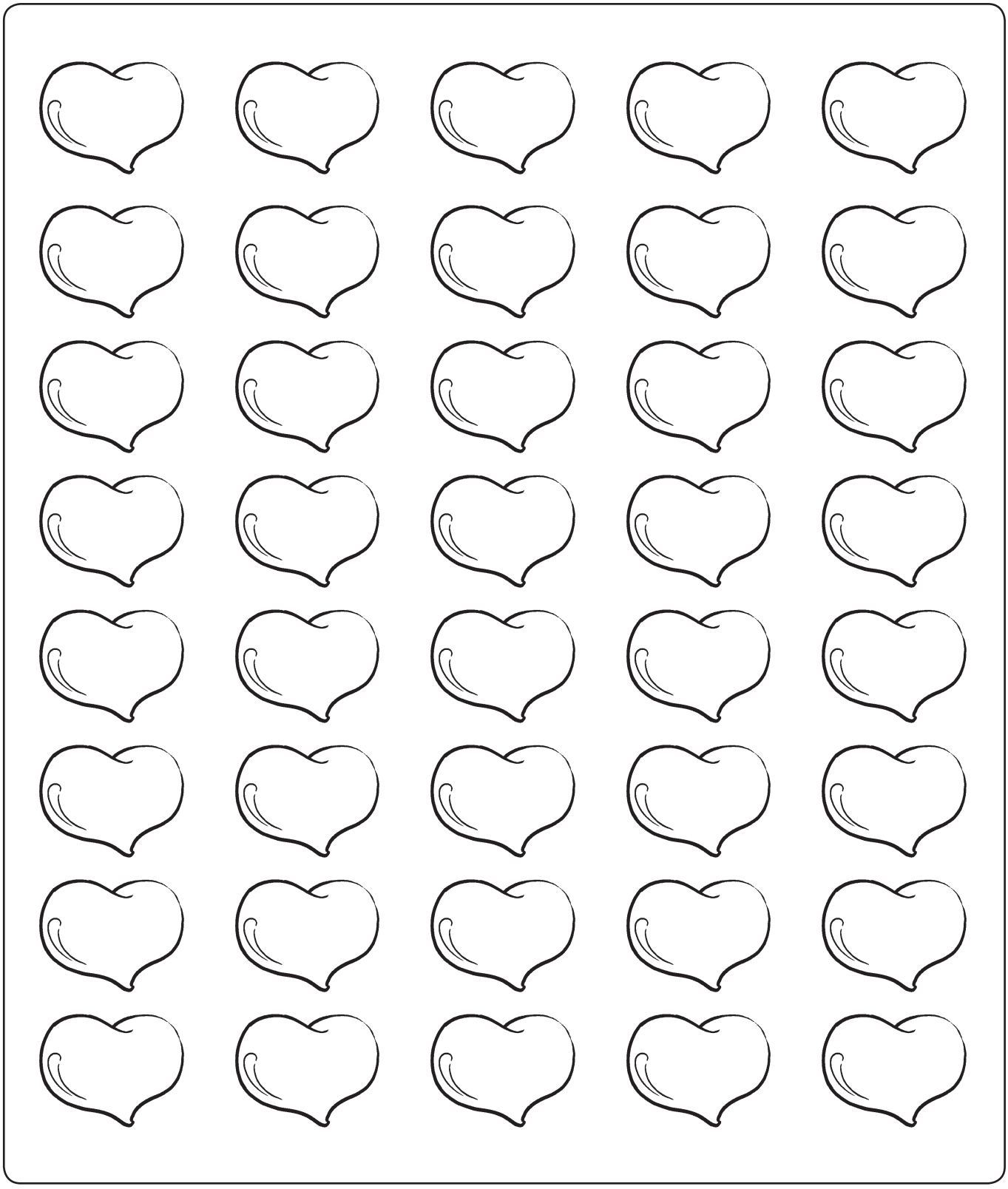

DATA: / /

DEPOIS DO **40**, TEMOS OUTROS NUMERAIS, CONTINUE ESCREVENDO.

41

42

43

44

45

46

47

48

49

DATA: / /

OBSERVE OS NOMES E PINTE O NUMERAL QUE REPRESENTA.

- QUARENTA E TRÊS

41 | 43 | 44 | 47

- QUARENTA E SETE

47 | 42 | 41 | 48

- QUARENTA E NOVE

43 | 45 | 46 | 49

- QUARENTA E DOIS

44 | 42 | 49 | 43

LIGUE OS NÚMEROS EM ORDEM CRESCENTE E DESCUBRA O DESENHO. DEPOIS, PINTE-O.

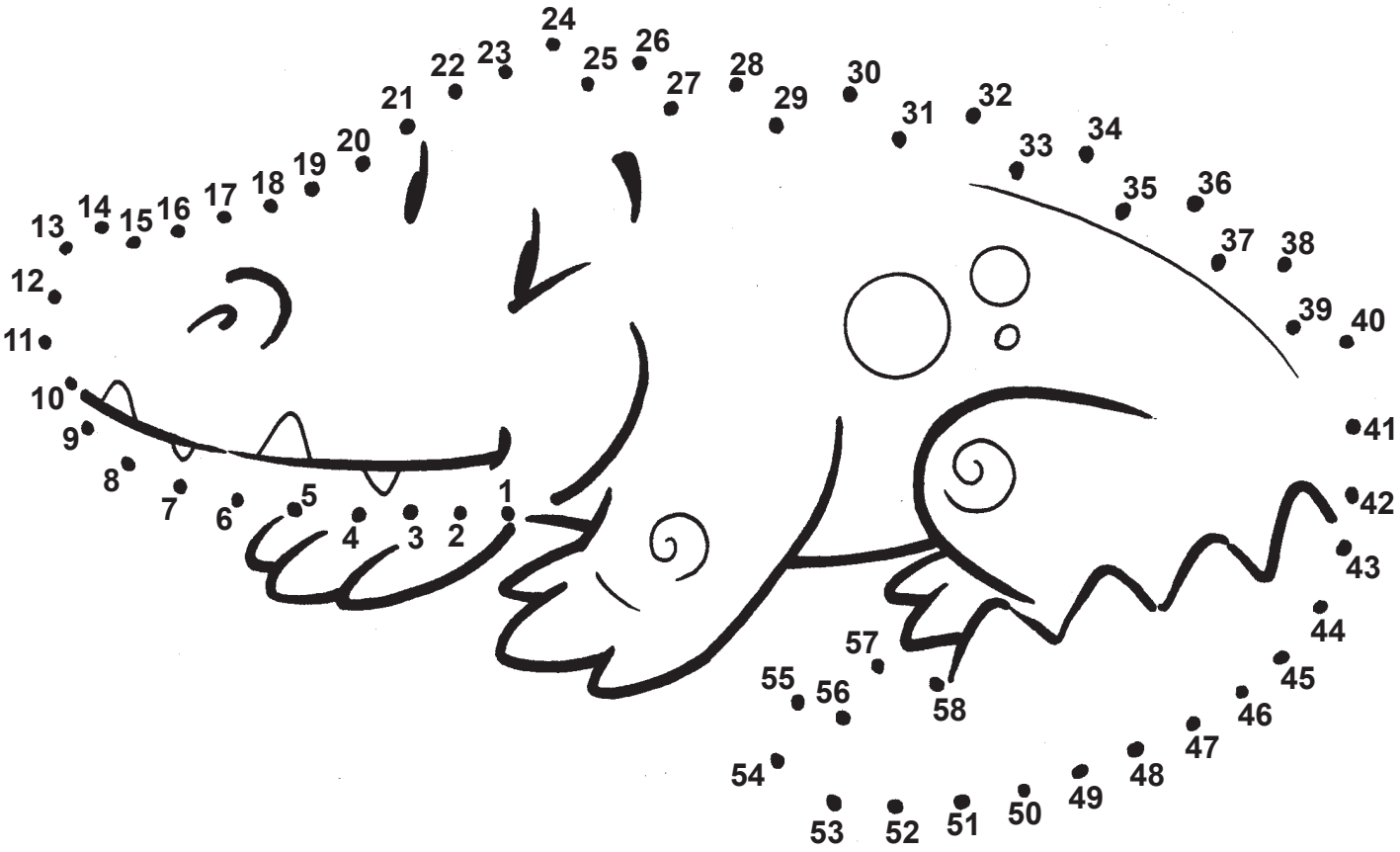

DATA: / /

CONTINUE O EXERCÍCIO.

11									
21									
31									
41									

ESCREVA OS NUMERAIS QUE VÊM ANTES E DEPOIS.

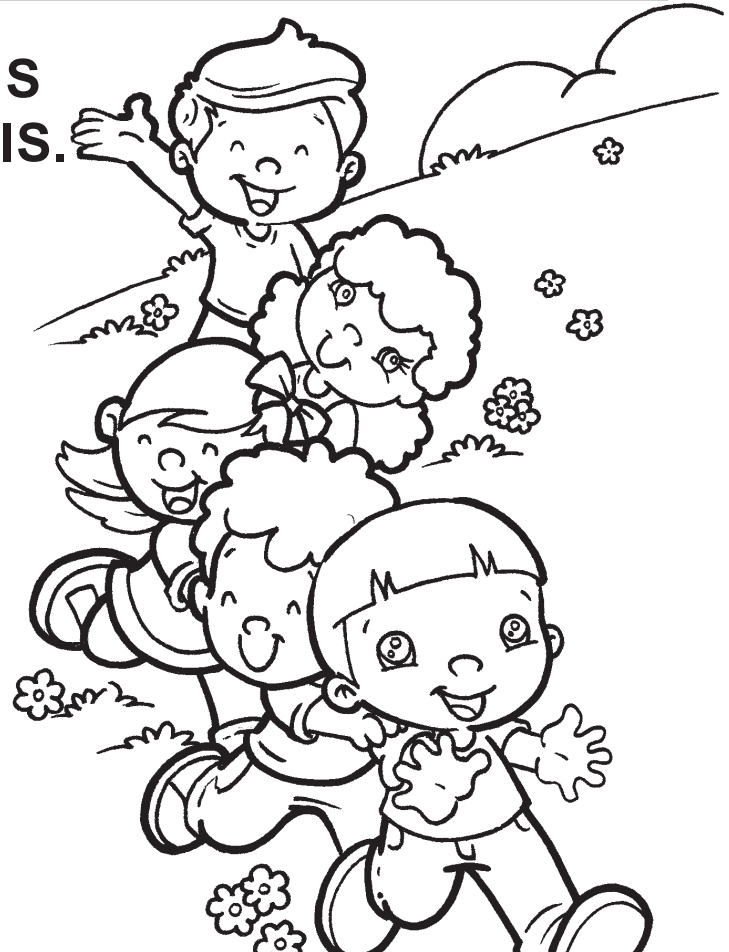

	16	
	33	
	25	
	49	